Geometrical Shape

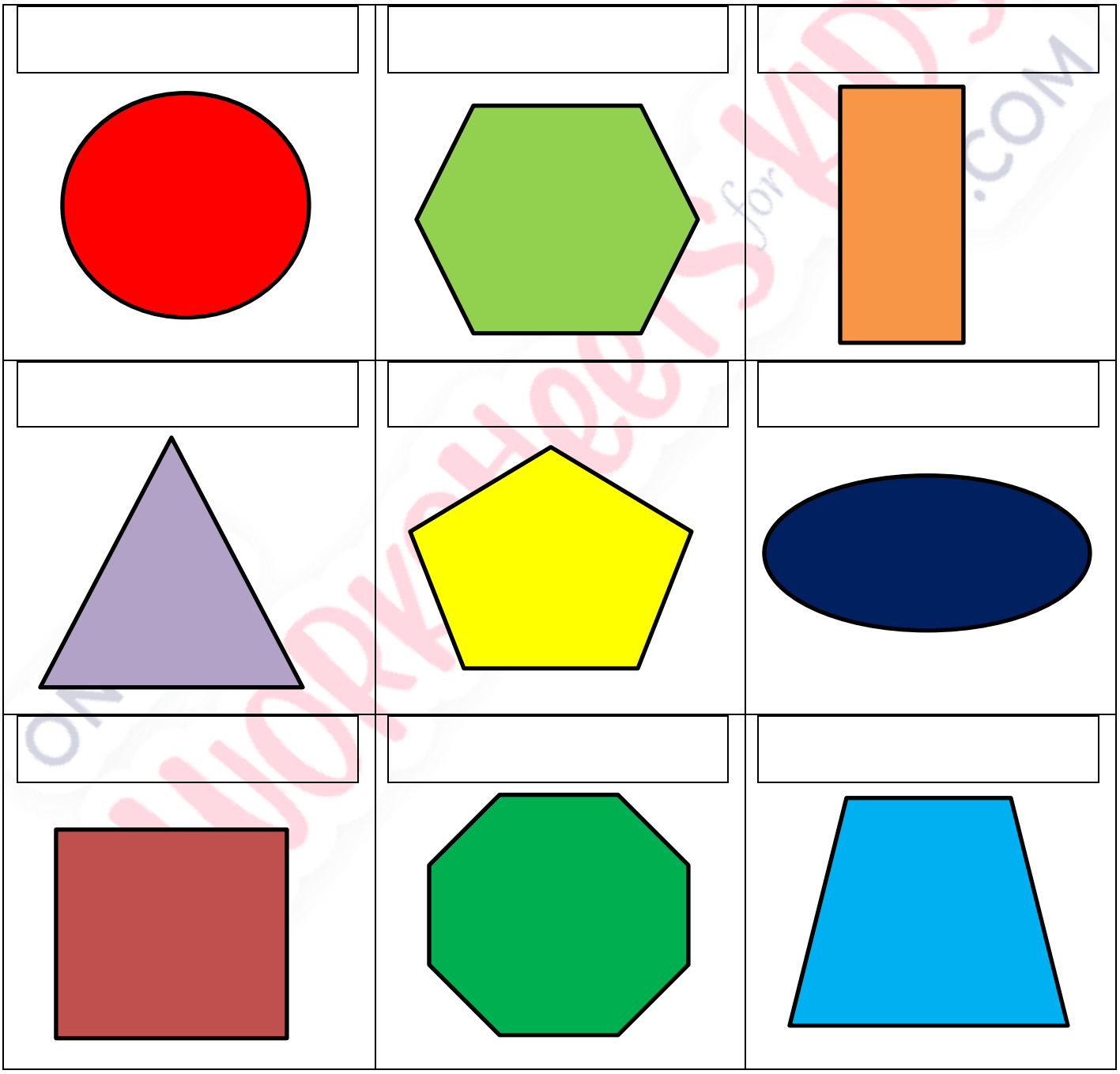

Q. From the word bank select the correct name of the given geometrical shapes and write above them.

Square	Circle	Pentagon	Hexagon	Rectangle
Octagon	Oval	Triangle	Trapezoid	