Facing left or right

Q: Is the frog facing left or right? Circle the correct answer.

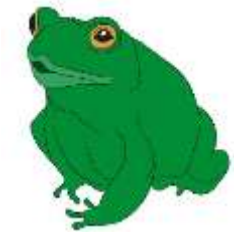	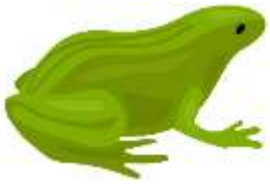	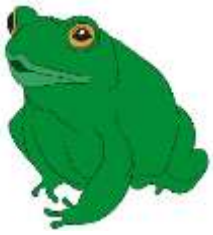
right / left	left / right	left / right

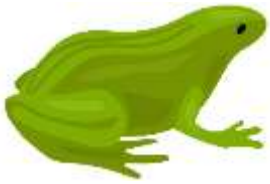	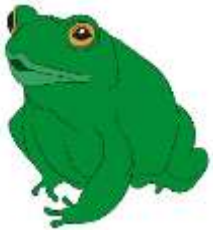	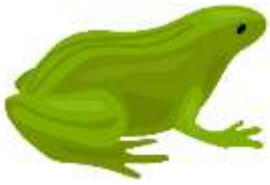
right / left	left / right	right / left

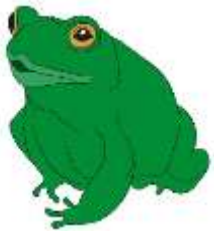	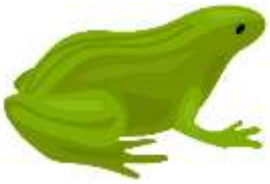	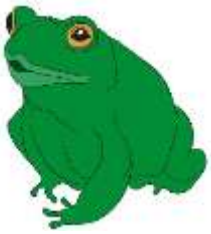
left / right	right / left	left / right