Telling Time

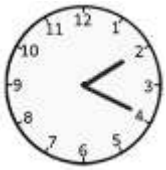

The small arm of clock tells the minutes and the long arm shows the hour.

Here the small arm is at 2 and long arm is at 4 which means 20 minutes, so the clock showing the time is 2:20

Q: Draw the arm on clock face according to the time given

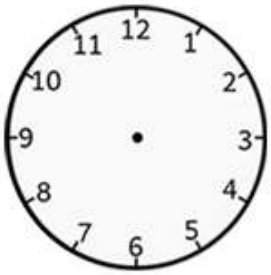 5:30	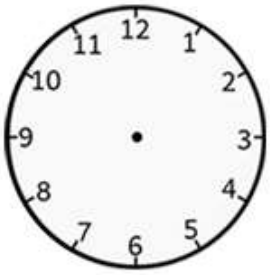 6:40	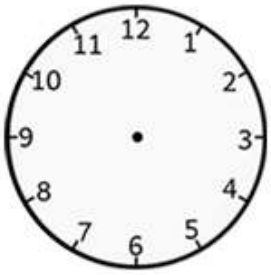 9:45
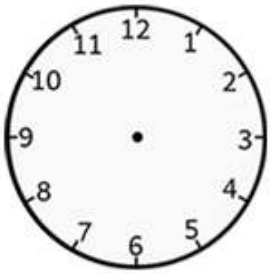 7:25	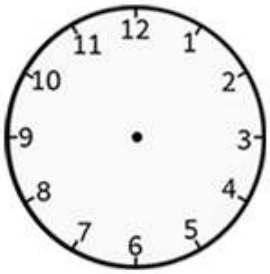 3:50	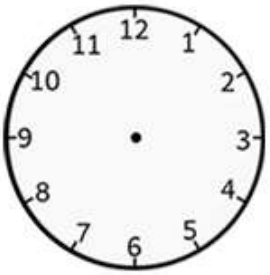 4:15
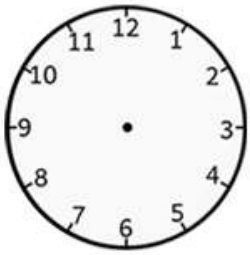 12:10	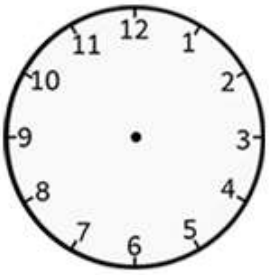 2:55	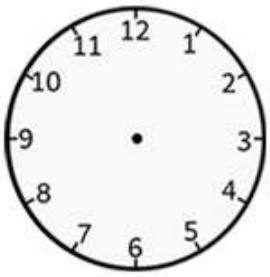 11:50