3D Shapes

Q: Circle the correct answer for each picture:

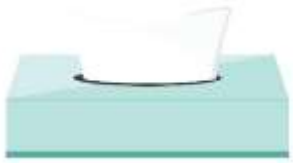	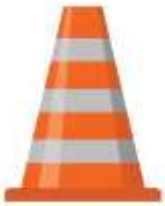	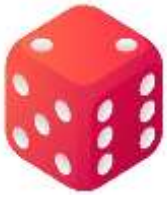
cube/ sphere / cuboid	cone / cube / cylinder	cylinder/ cube / cone

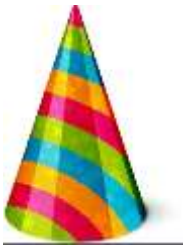	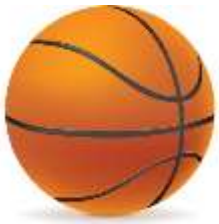	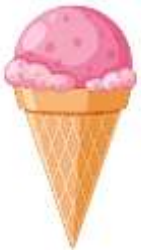
cone / sphere /cylinder	sphere/ cylinder / cone	cuboid / cone / circle

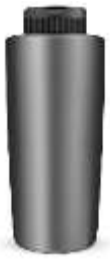	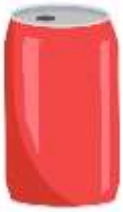	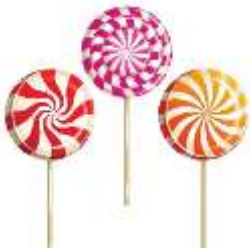
sphere/ prism/ cylinder	cube/ cylinder/ cone	sphere/ cone/ cylinder