Understanding "between"

Q: Circle the shape that is between the other shapes.

1.

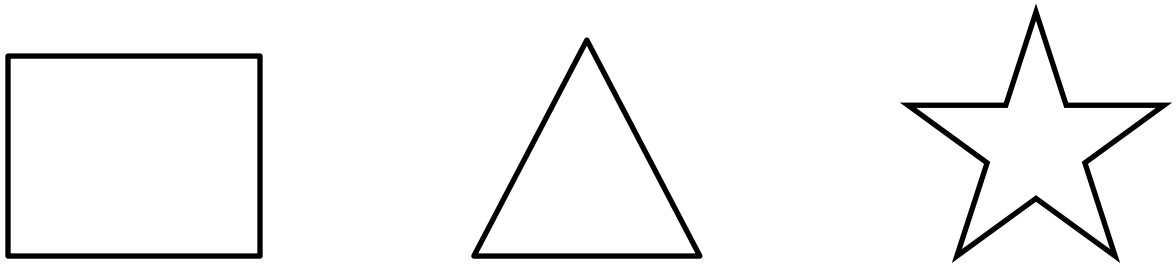

2.

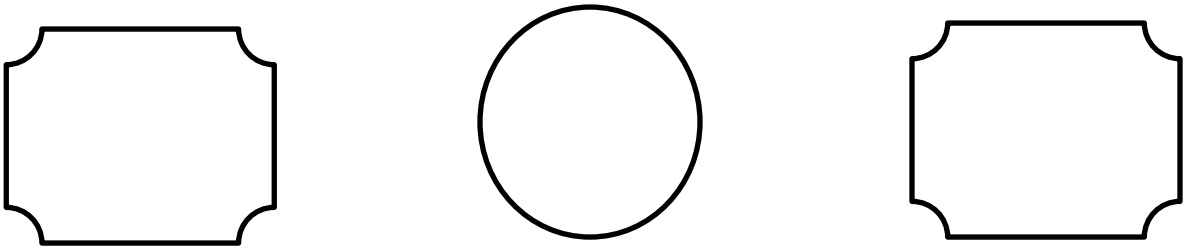

3.

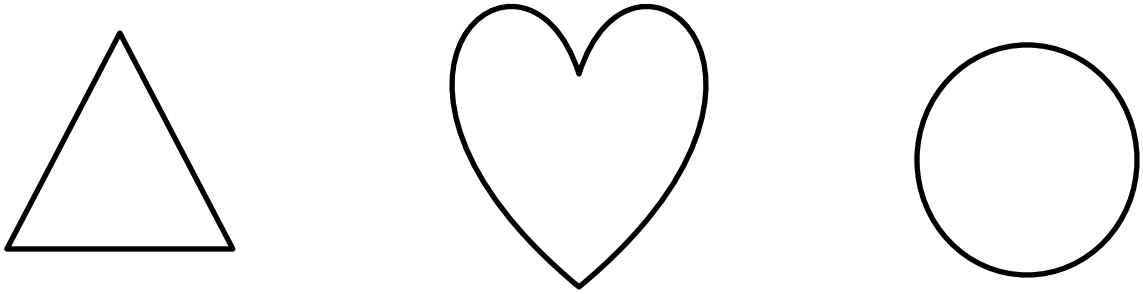

4.

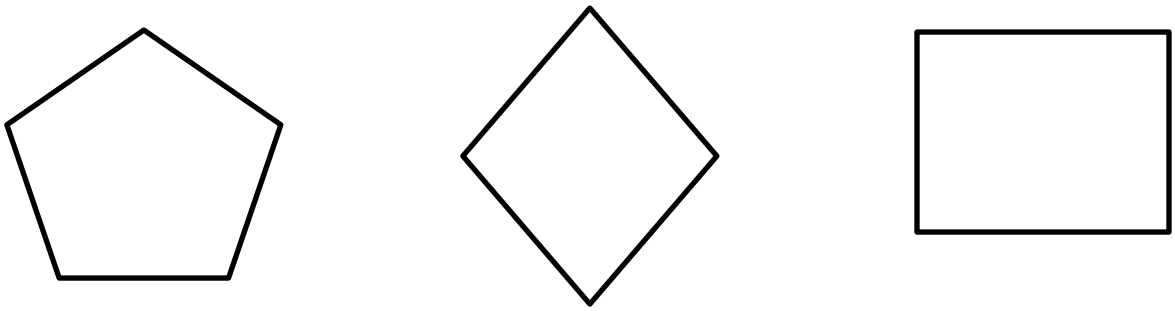