# Money

Q. Count the given bills and write the total.

| | | |
|---|---|---|
| 1 | 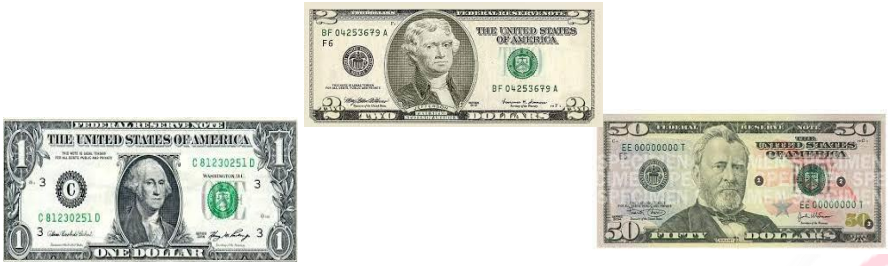 | _____ Dollars |
| 2 | 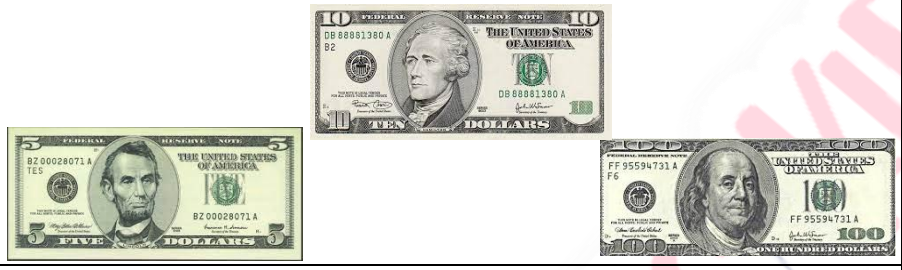 | _____ Dollars |
| 3 | 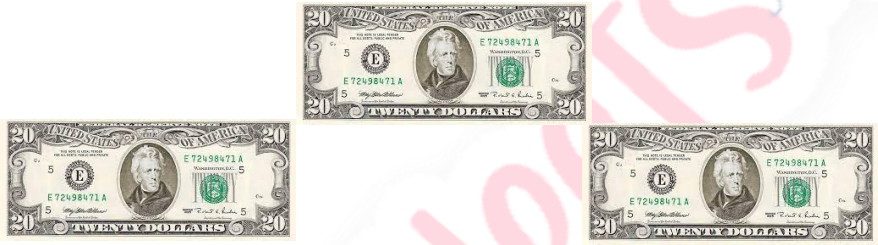 | _____ Dollars |
| 4 | 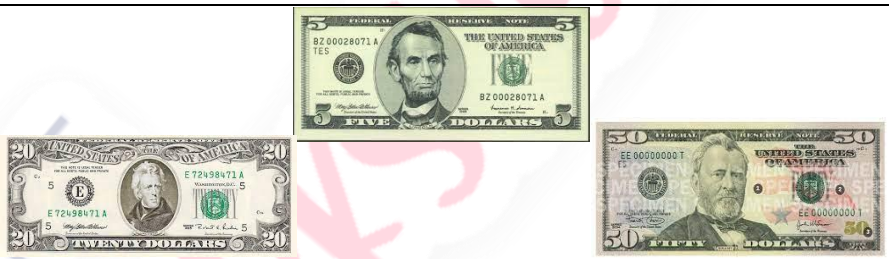 | _____ Dollars |
| 5 | 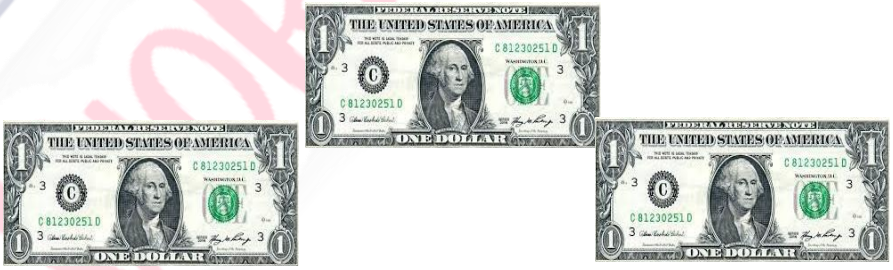 | _____ Dollars |
| 6 | 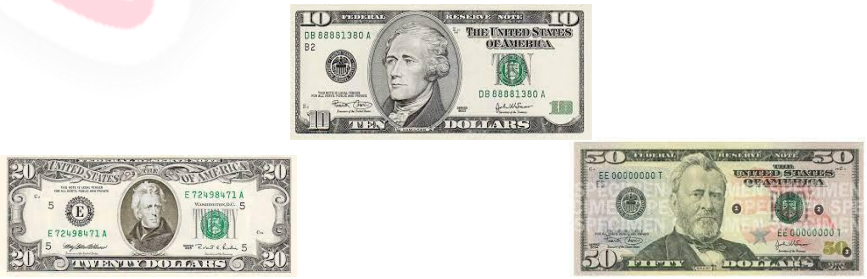 | _____ Dollars |