3D Shapes

Q: Circle the correct word to describe each shape:

1. 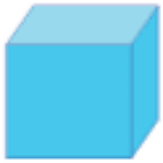	**sphere**	**cube**	**pyramid**	**cylinder**
2. 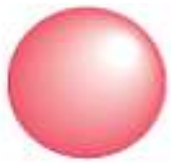	**cylinder**	**square**	**sphere**	**triangle**
3. 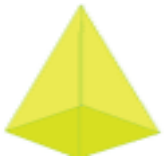	**pyramid**	**prism**	**cone**	**sphere**
4. 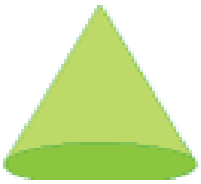	**cone**	**circle**	**cuboid**	**cylinder**
5. 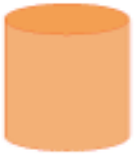	**triangle**	**cuboid**	**cylinder**	**prism**