Telling Time

The small arm of clock tells the minutes and the long arm shows the hour.

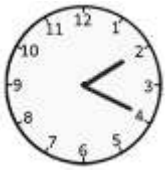

Here the small arm is at 2 and long arm is at 4 which means 20 minutes, so the clock showing the time is 2:20

Q: Draw the arm on clock face according to the time given

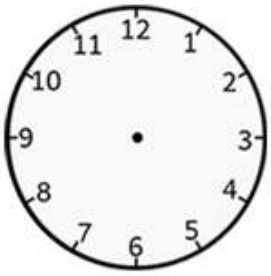 3:30	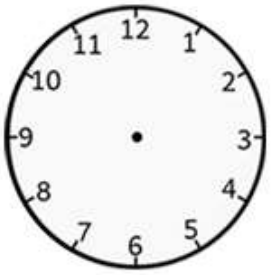 7:40	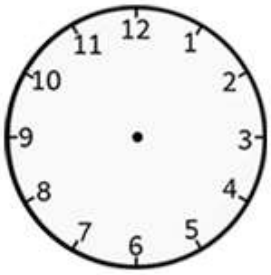 6:15
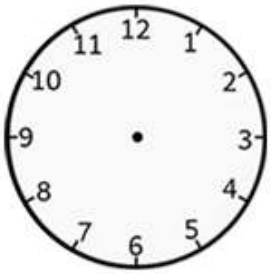 8:25	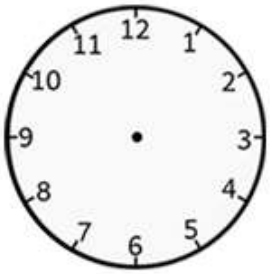 9:10	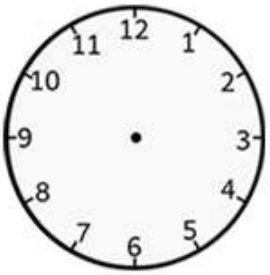 5:15
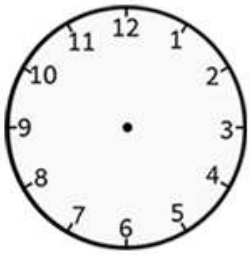 1:10	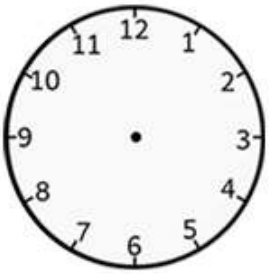 12:55	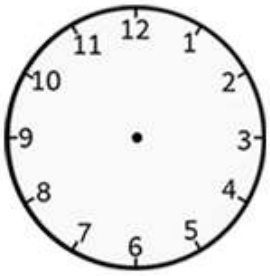 7:50