Cone

Q: Circle, count and write the number of cones in the blank:

_____	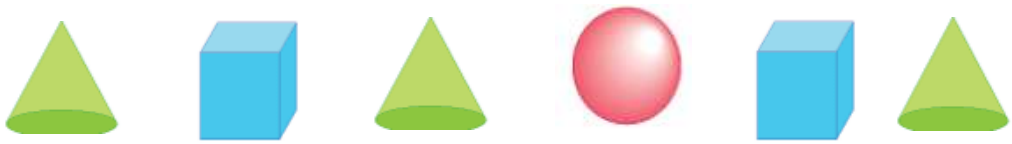
_____	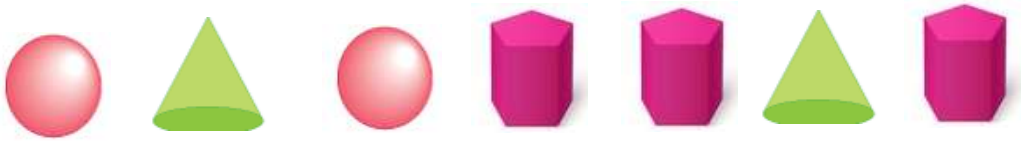
_____	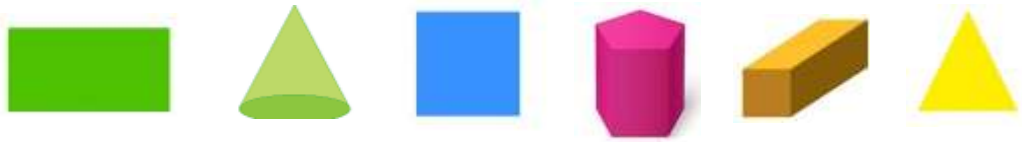
_____	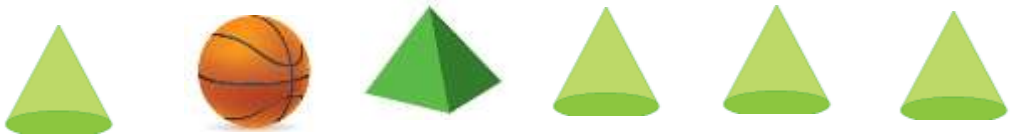
_____	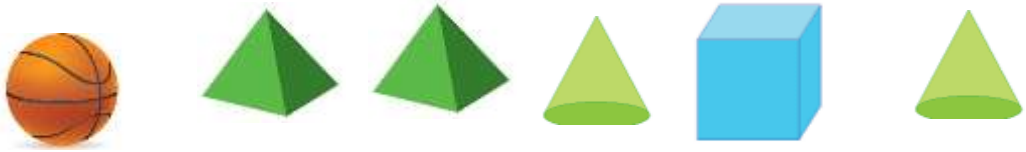