Solid Shape

Q. Identify each shape as 2D or 3D and tick the correct option.

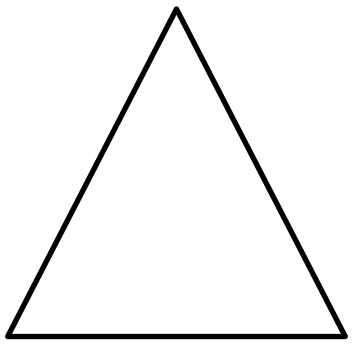

2D	3D

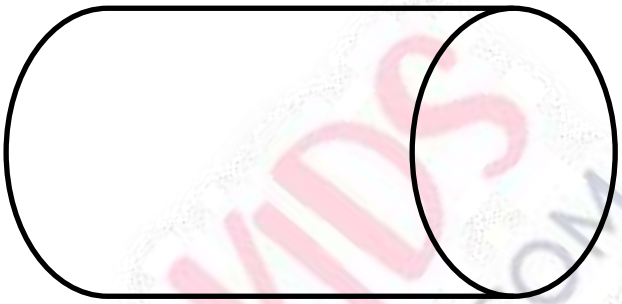

2D	3D

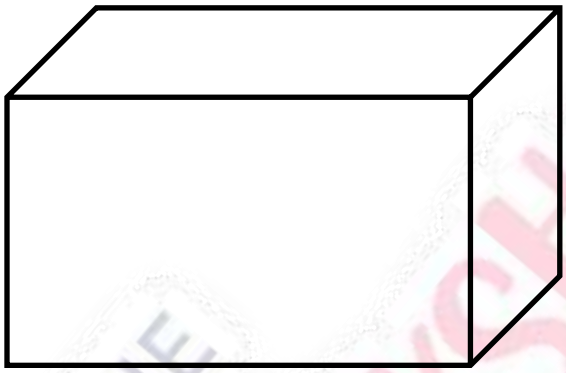

2D	3D

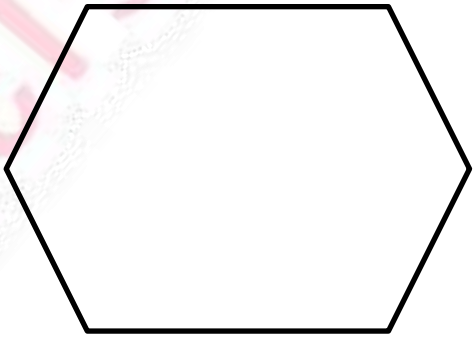

2D	3D

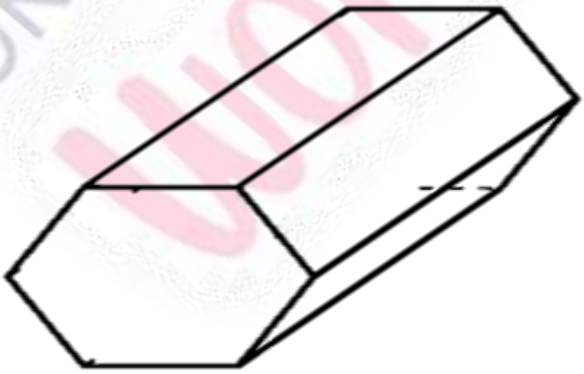

2D	3D

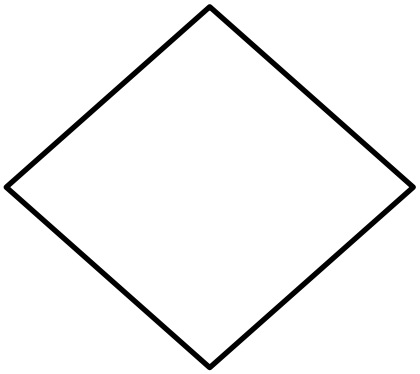

2D	3D