Money

Q. Count the given bills and write the total.

1	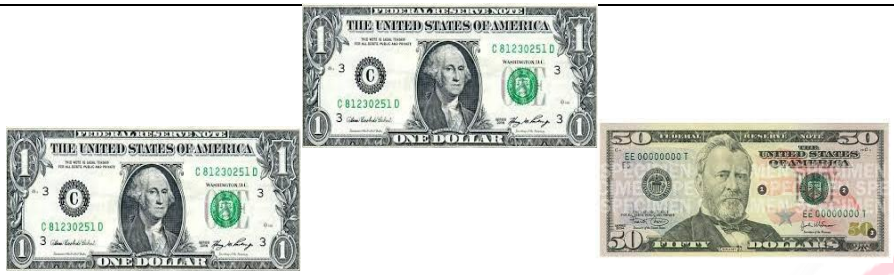	_____ Dollars
2	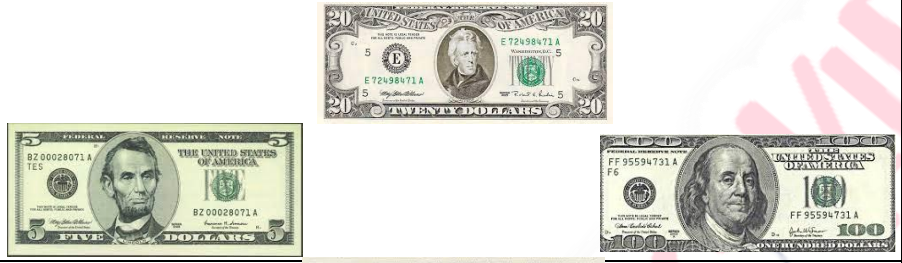	_____ Dollars
3	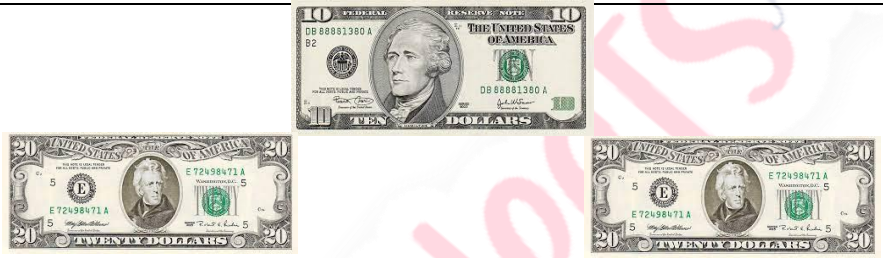	_____ Dollars
4	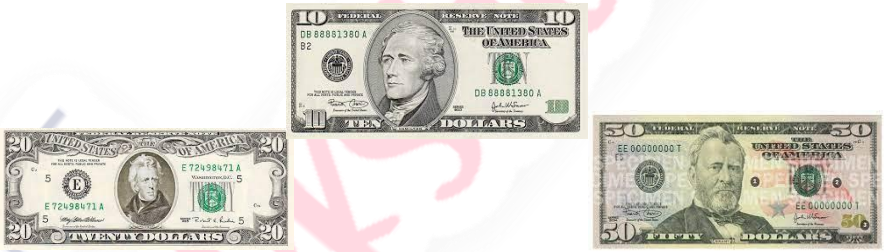	_____ Dollars
5	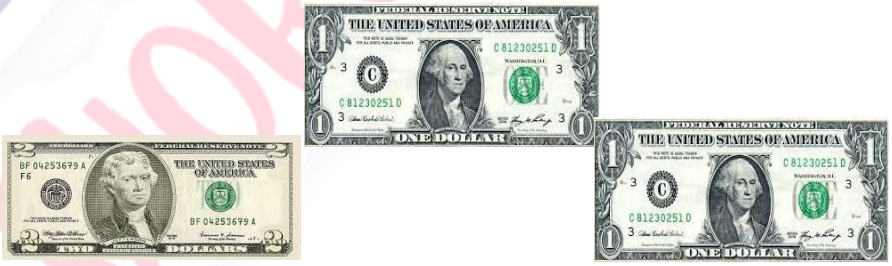	_____ Dollars
6	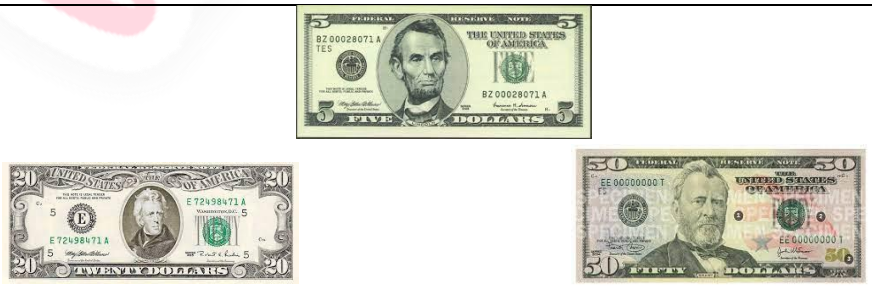	_____ Dollars