Cube

Q: Circle, count and write the number of cubes in the blank:

_____	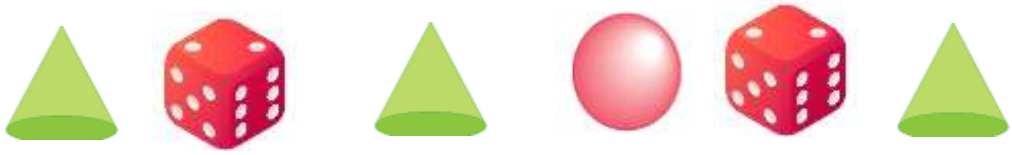
_____	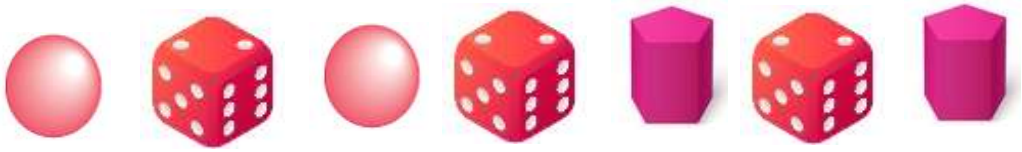
_____	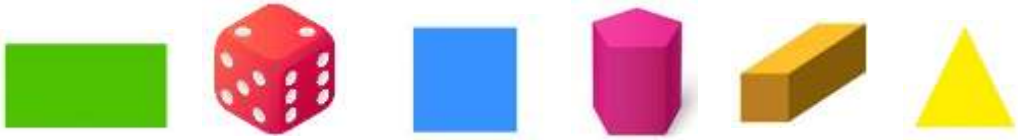
_____	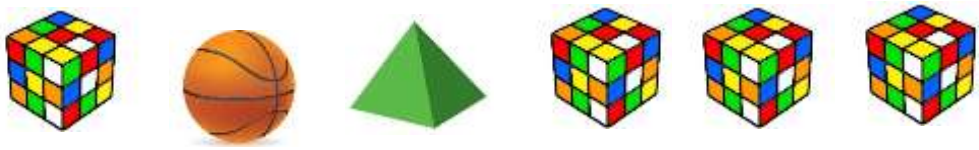
_____	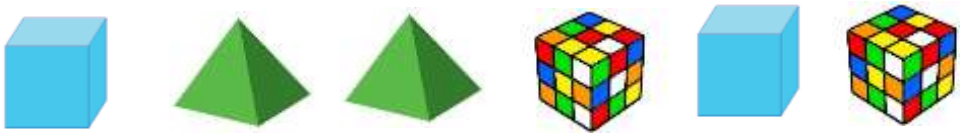