Telling Time

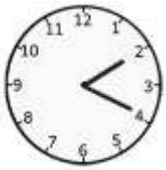

The small arm of clock tells the minutes and the long arm shows the hour.

Here the small arm is at 2 and long arm is at 4 which means 20 minutes, so the clock showing the time is 2:20

Q: Draw the arm on clock face according to the time given

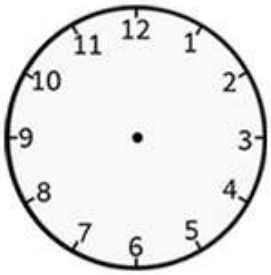 6:35	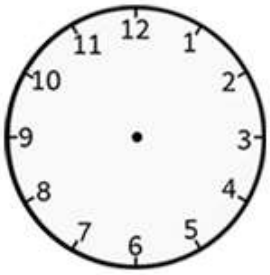 4:20	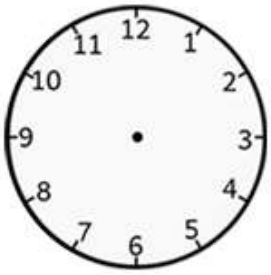 12:45
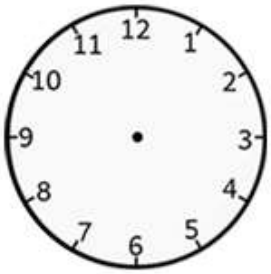 11:25	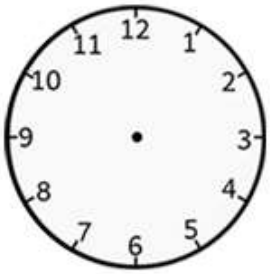 3:55	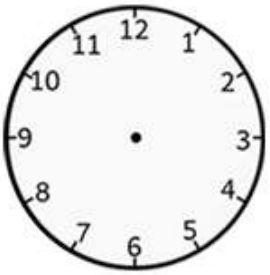 4:00
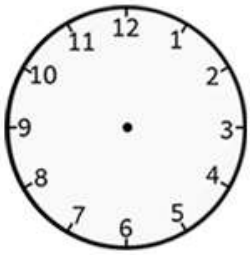 6:00	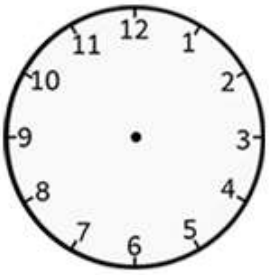 2:00	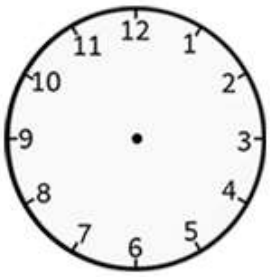 11:00